Grade	Score
1	9
2	8-7
3	6-5
4	4↓

Name: _____

Assessment K.CC. 4, K.CC.5

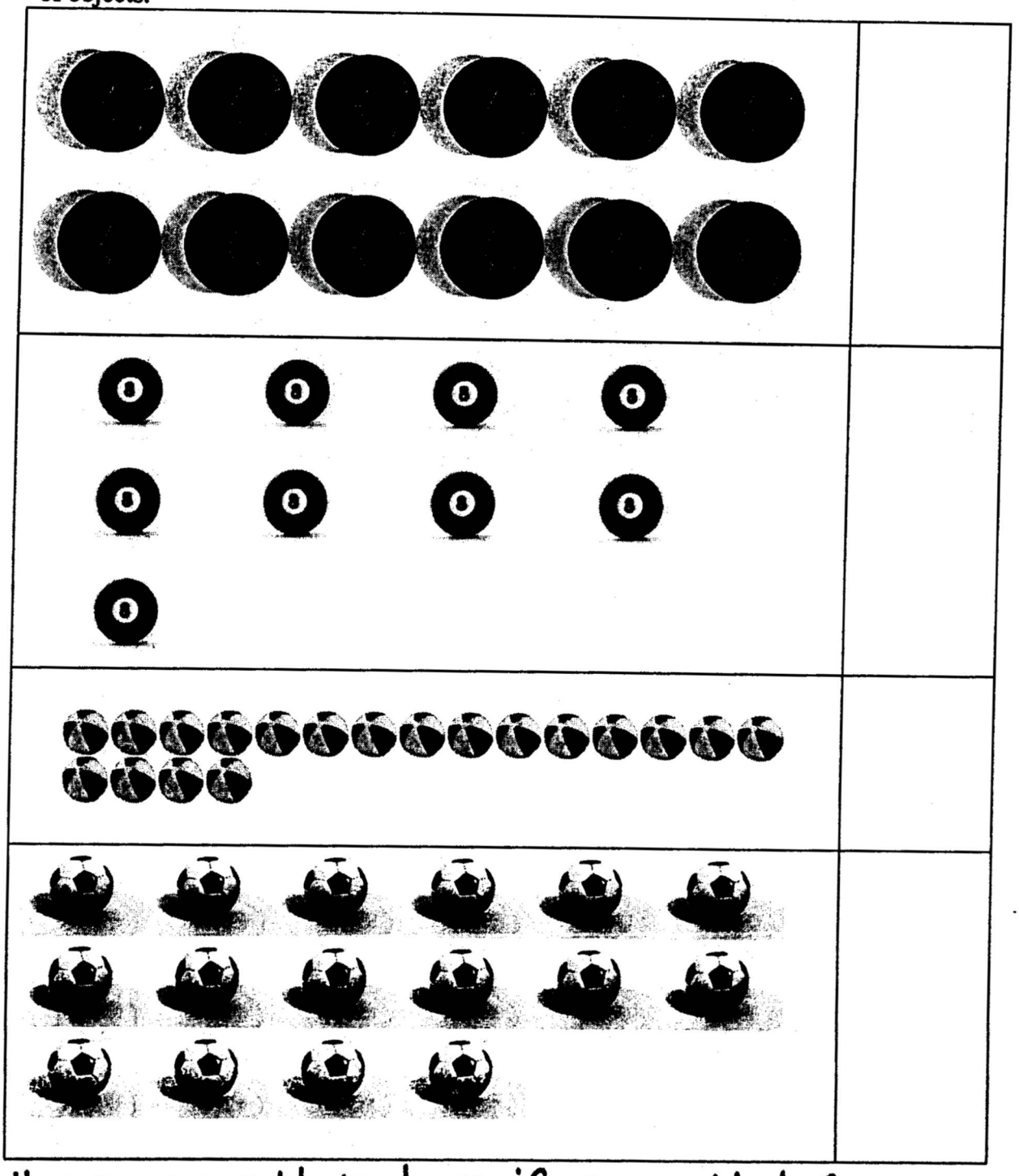

Directions: Count the objects below and write the number in the box that matches the set of objects.

How many would you have if you added 2 more soccer balls?