Grade	Score
6-5	1
4	2
3	3
2↓	4

Name: _____

Core Standard K.NBT.1 Composing and decomposing numbers from 11-19 into tens and ones

Directions: students will write the number represented by the rods and cubes or draw the rods and cubes for the number.

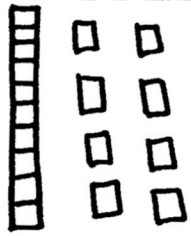	
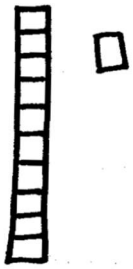	
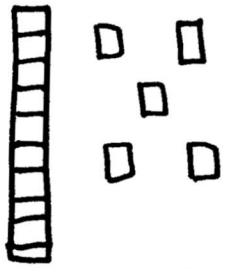	
19	
13	

Explain how you made the number 13?